Name:

DAY 01

1 *What are three things you notice about the sentence below?*

Can you grab that map?

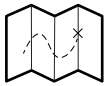

2 *Circle the correct spelling for each picture.*

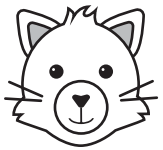

kat cate cat

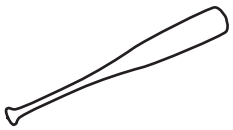

dat bat batt

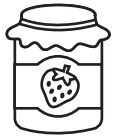

3

drat

something you say when you feel annoyed or upset

(interjection)

Max drops the jam and says, "***Drat***!"

How does Max feel?

4

and

a	n	
	n	

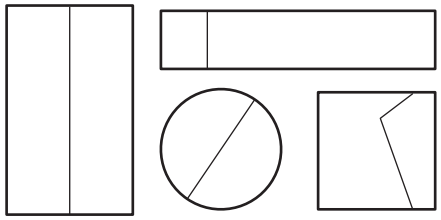

5 *Circle shapes that show halves.*

***Halves** are two equal parts of a whole.*

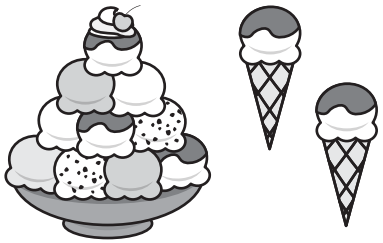

6 *Write the number.*

10 and 2 make _____.

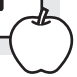

7 *Write 2 things you notice about this chart.*

Favorite Kind of Apple

red	yellow	green
𝍸	𝍸	𝍸

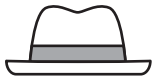

8

Sam has 4 hats. Then he gets 1 more.

How many hats does he have now?

© Second Story Window

ShopSecondStoryWindow.com

Name:

DAY 02

1 *Circle the capital that begins each sentence.*

Can you grab that map?

The cap is for Dan.

He had the jam for lunch.

2 *Sort the words by their spelling pattern.*

chat | shop | shut | chop

sh-	ch-

3

drat

something you say when you feel annoyed or upset

(interjection)

*What does **drat** have to do with a stubbed toe?*

4 *Write the words in ABC order.*

pan

mash

flat

a b c d e f g h i j k l m
n o p q r s t u v w x y z

5 *Find the whole and the parts.*

The whole is _____.

The parts are _____

and _____.

6 *How many are there?*

_____

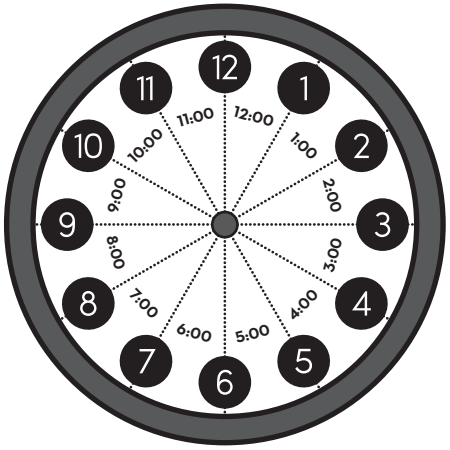

7 *The area between the 1 and 2 is the 1 o'clock hour.*
Shade the 1 o'clock space.

8

Ann had 4 bags. She lost one.
How many bags does she have left?

© Second Story Window

ShopSecondStoryWindow.com

Name:

DAY 03

1 *Write the first word of each sentence with a capital.*

_____ you grab that map?
can

_____ can chat with Jan.
she

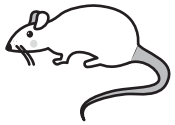

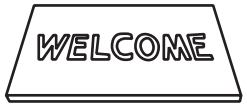

2 *Write the word that matches each picture.*

pat | hat | mat | rat

3

drat

something you say when you feel annoyed or upset

(interjection)

*Dad said, "**Drat!**" when he saw...*

4

one

o	n	
		e

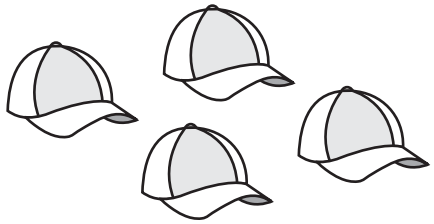

5 *Cross out ☒ one and find the answer.*

1 less than 4 is _____.

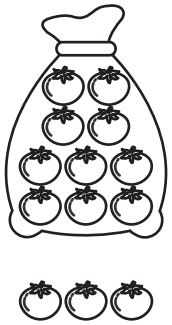

6 *Circle the number word that tells how many.*

seventeen

twelve

thirteen

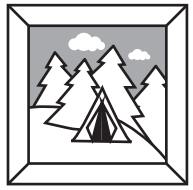

7 *Circle the shapes that are the same shape as the frame.*

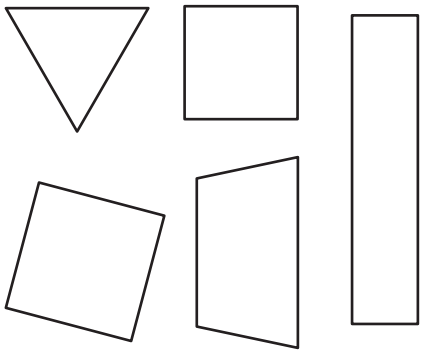

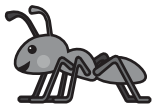

8

2 ants are on the grass. 4 ants are on the hill.

How many MORE ants are on the hill than on the grass?

© Second Story Window

ShopSecondStoryWindow.com

Name:

DAY 04

1 *Rewrite the sentence correctly.* i had chips in my bag.

2 *Circle & write the word that has the same vowel sound as the picture.*

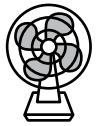	had fun pit	
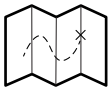	mop red tag	

3 **drat**

something you say when you feel annoyed or upset

(interjection)

*What might make you say **drat**?*

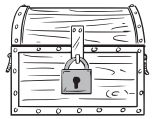

4 **(un-)**

"not" or "to remove"

They decided to **unlock** *the treasure chest.*

_____ ***+ lock = unlock***

prefix

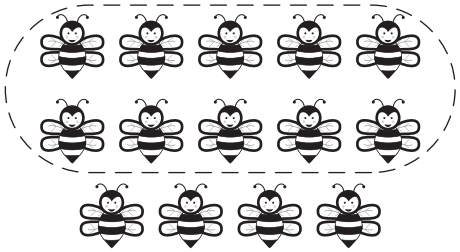

5 *Circle a group of 10. Then write the total amount.*

_____

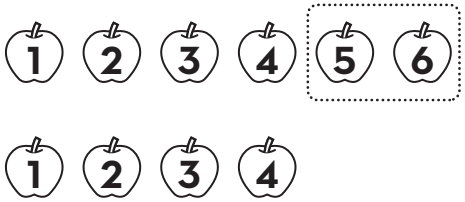

6 *Compare the pictures and write how many more.*

6 is _____ more than 4.

7 *3 bats are flying. Each bat has 2 wings.*
How many wings are there in all?

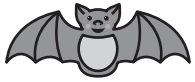

8 *Skip count by 10.*

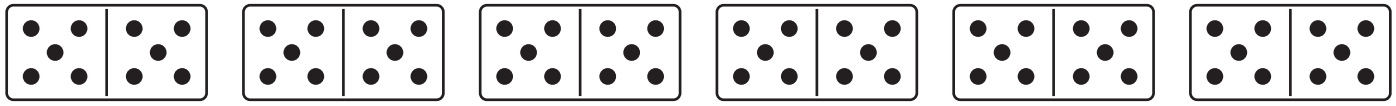

10 ◯ ◯ 40 ◯

© Second Story Window

ShopSecondStoryWindow.com

Name:

DAY 05

1 *Write a sentence about a sad man. Remember the capital!*

2 *Write the first word of each sentence with a capital.*

_____ the jam for lunch.
grab

_____ is such a bad plan!
that

_____ you chat with Nan?
can

3 *Draw a line to connect each word to the correct meaning.*

chop	jab	drat

to poke at something	*something to say if you feel annoyed or upset*	*to cut up*

4

now

	o	w
n		

5 *Solve.*

1 + 1 = ◯
2 + 3 = ◯
5 − 4 = ◯
3 − 1 = ◯

6 *Draw more oranges to make the number.*

11

◯◯◯◯◯◯◯◯◯◯

10 and 1 make _____.

7 *There are 5 cats. 3 of the cats are black and the rest are tan.* ***How many of the cats are tan?***

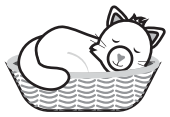

8 *Measure the items.*

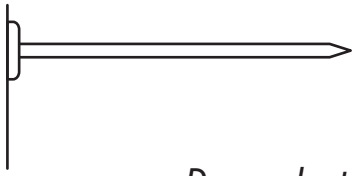

Draw a shorter nail.

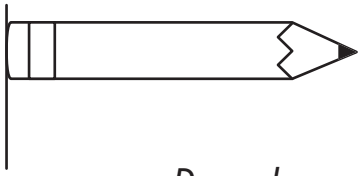

Draw a longer pencil.

© Second Story Window

ShopSecondStoryWindow.com

Name:

DAY 06

1 *What are three things you notice about the sentence below?*

Can a fish clap?

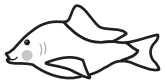

2 *Circle the correct spelling for each picture.*

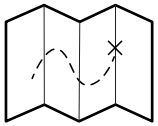

mapp map mape

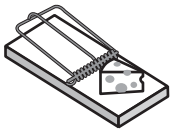

trap trape trab

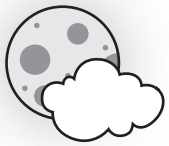

3

dim

not very bright or clear

(adjective)

Clouds made the moon look ***dim***.

What does the moon look like?

4

the

		e
	h	

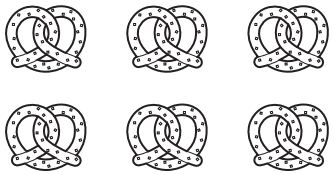

5 *Show how 2 friends can share 6 pretzels so they each get the same number of pretzels.*

Each person will get _____ pretzels.

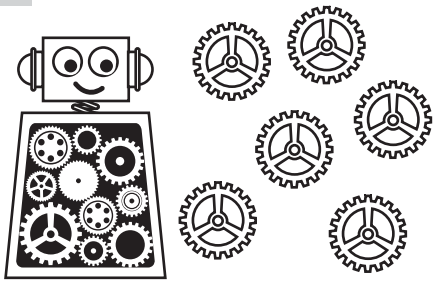

6 *Write the number.*

10 and 6 make _____.

7 *Use the graph to answer the questions.*

Favorite Kind of Apple

red	yellow	green
𝍸 I	III	𝍸

_____ kids chose red.

_____ kids chose green.

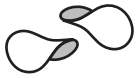

8 *Jack ate 3 chips. Then he ate 2 more chips.*

How many chips did he eat in all?

© Second Story Window

ShopSecondStoryWindow.com

Name:

DAY 07

1 *Circle the ending punctuation of each sentence.*

Can a fish clap?

One of them did it!

I wish I could snap.

2 *Sort the words by their spelling pattern.*

fish | bath | mash | with

-sh	-th

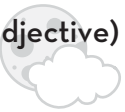

3

dim

not very bright or clear

(adjective)

*What does **dim** have to do with a lamp?*

4 *Write an antonym for each word.*

dry _____

little _____

happy _____

***Antonyms** are words that mean the opposite.*

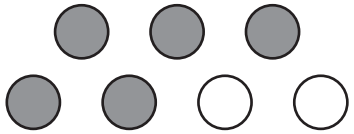

5 *Find the whole and the parts.*

The whole is _____.

The parts are _____

and _____.

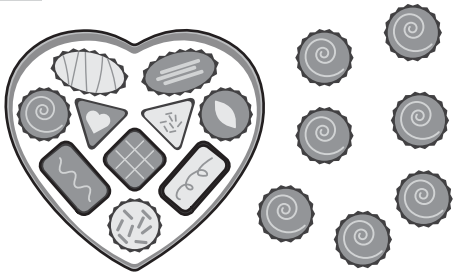

6 *How many are there?*

_____

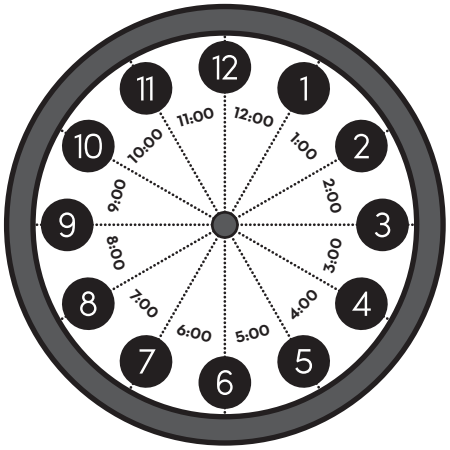

7 *The area between the 9 and 10 is the 9 o'clock hour.*

Shade the 9 o'clock space.

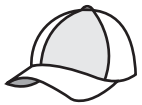

8

Kim had 6 caps. She gave 3 to Will.

How many caps does she have left?

© Second Story Window

ShopSecondStoryWindow.com

Name:

DAY 08

1 *Write the ending punctuation for each sentence.*

That lamp is too dim_____

Did he nap in the bath_____

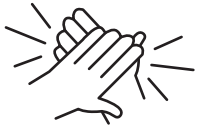

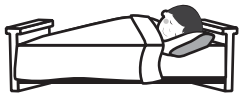

2 *Write the word that matches each picture.*

chap | nap | clap | rap

3

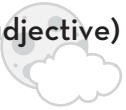

dim

not very bright or clear

(adjective)

*The stars were so **dim** that...*

4

was

	a	s
w		

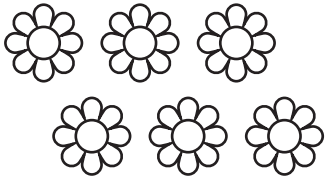

5 *Draw one more flower and find the answer.*

1 more than 6 is _____.

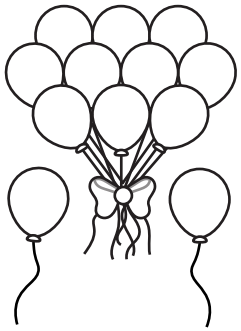

6 *Circle the number word that tells how many.*

nineteen

twelve

eleven

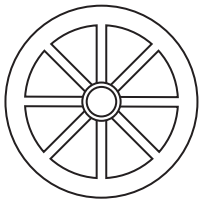

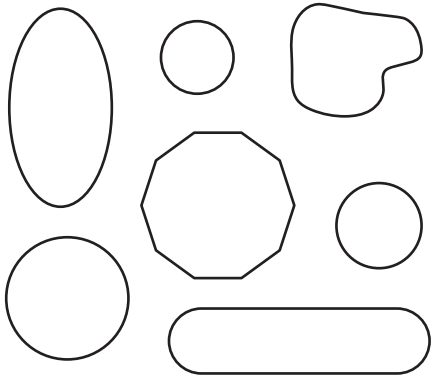

7 *Circle the shapes that are the same shape as the wheel.*

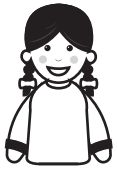

8

There are 6 kids in the sand. There are 2 kids on the grass.

How many MORE kids are in the sand than on the grass?

© Second Story Window

ShopSecondStoryWindow.com

Name:

DAY 09

1 *Rewrite the sentence correctly.* that was such a big fish

2 *Circle & write the word that has the same vowel sound as the picture.*

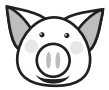	pug sit bag	
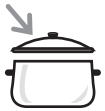	hip log lad	

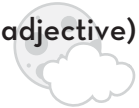

3 **dim**

not very bright or clear

(adjective)

*What have you seen that looked **dim**?*

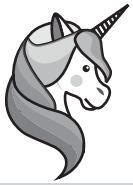

4 **(-ful)**

"full of"

Wanting a unicorn is **wishful** *thinking.*

wish + _____ = wishful
suffix

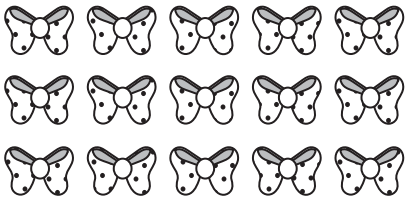

5 *Circle a group of 10. Then write the total amount.*

_____

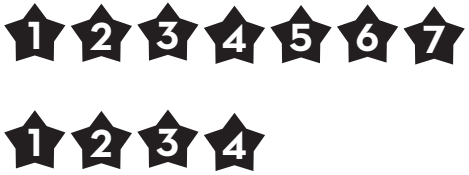

6 *Compare the pictures and write how many more.*

7 is _____ more than 4.

7 *There are 2 kids.* ***How many thumbs are there?***

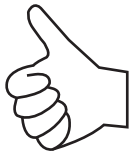

8 *Skip count by 5.*

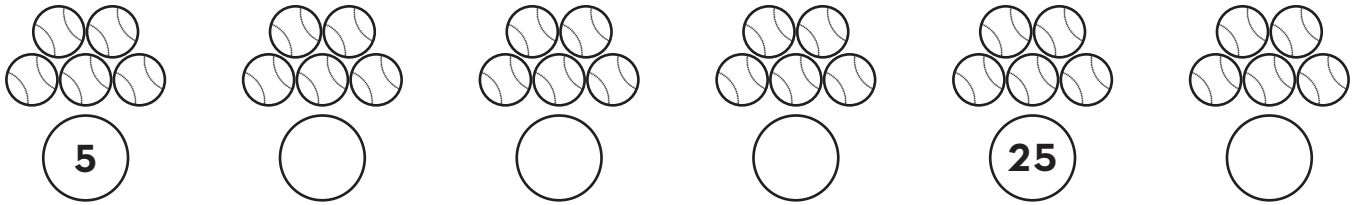

© Second Story Window

ShopSecondStoryWindow.com

Name:

DAY 10

1 *Write a sentence about what you would do if you were rich. Remember the capital and punctuation!*

2 *Write the first word of each sentence with a capital.*

_____ that one for him?
was

_____ was just an inch.
that

_____ had such a long nap!
she

3 *Draw a line to connect each word to the correct meaning.*

drat	chum	dim
something to say if you feel annoyed or upset	*not very bright or clear*	*a friend*

4 **until**

	n	t		l
u	n		i	

5 *Solve.*

6 − 1 = ◯
5 − 2 = ◯
0 + 6 = ◯
3 + 1 = ◯

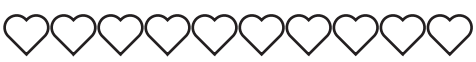

6 *Draw more hearts to make the number.*

18

10 and 8 make _____.

7

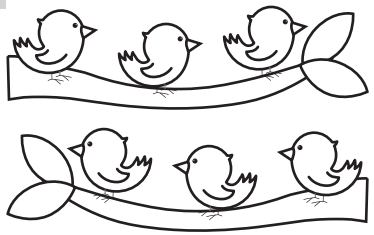

There are _____ birds on each branch.

There are 2 branches.

There are _____ birds in all.

3 + 3 = ◯

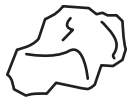

8 *There are 5 scraps of paper. 3 are on the floor and the rest are on the desk.*
How many scraps are on the desk?

© Second Story Window

ShopSecondStoryWindow.com

Name:

DAY 01

1 *What are three things you notice about the sentence below?*

Can you grab that map?

Answers will vary, but may include ideas such as: ***it starts with a capital, ends with a punctuation, it's a question, it has 5 words, 4 words have an a, etc.***

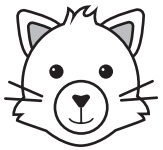

2 *Circle the correct spelling for each picture.*

kat cate cat

cat

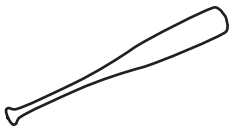

dat bat batt

bat

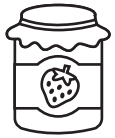

3

drat

something you say when you feel annoyed or upset

(interjection)

Max drops the jam and says, "***Drat***!"

How does Max feel?

Max feels upset or annoyed.

4

and

a	n	d
a	n	d
a	n	d

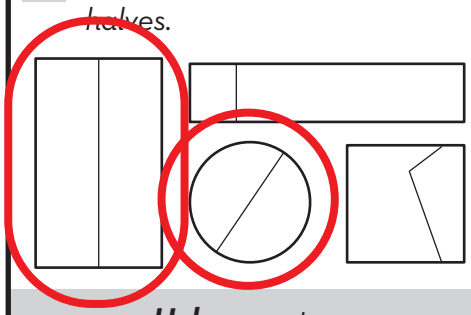

5 *Circle shapes that show halves.*

Halves *are two equal parts of a whole.*

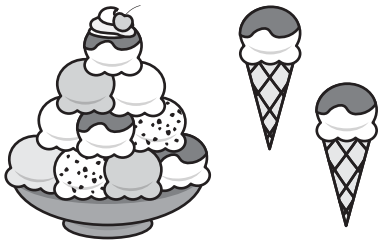

6 *Write the number.*

10 and 2 make **12**.

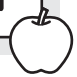

7 *Write 2 things you notice about this chart.*

Favorite Kind of Apple

red	yellow	green
𝍸	𝍷	𝍸

Answers will vary, but may include ideas such as: ***red had the most, yellow has the least, green has 5, there are 3 choices, etc.***

8

Sam has 4 hats. Then he gets 1 more.

How many hats does he have now?

5 hats

4 + 1 = 5

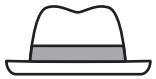

© Second Story Window

ShopSecondStoryWindow.com

Name:

DAY 02

1 *Circle the capital that begins each sentence.*

Can you grab that map?
The cap is for Dan.
He had the jam for lunch.

2 *Sort the words by their spelling pattern.*

chat | shop | shut | chop

sh-	ch-
shop	chat
shut	chop

3

drat

something you say when you feel annoyed or upset

(interjection)

*What does **drat** have to do with a stubbed toe?*

Stubbing your toe might make you feel upset or annoyed, so you might say, "Drat!"

4 *Write the words in ABC order.*

pan
mash
flat

flat
mash
pan

a b c d e f g h i j k l m
n o p q r s t u v w x y z

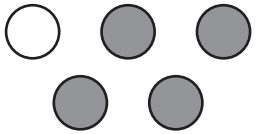

5 *Find the whole and the parts.*

The whole is **5**.

The parts are **1**

and **4**.

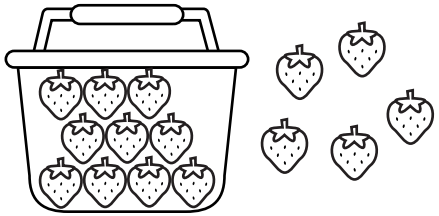

6 *How many are there?*

15

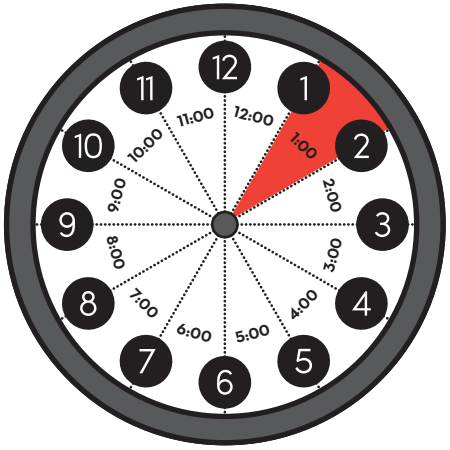

7 *The area between the 1 and 2 is the 1 o'clock hour.*
Shade the 1 o'clock space.

8 *Ann had 4 bags. She lost one.*
How many bags does she have left?

3 bags

4 – 1 = 3

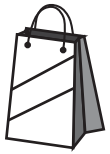

© Second Story Window

Name:

DAY 03

1 *Write the first word of each sentence with a capital.*

Can you grab that map?
can

She can chat with Jan.
she

2 *Write the word that matches each picture.*

pat | hat | mat | rat

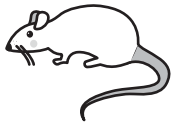

rat

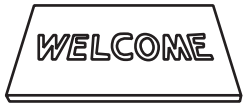

mat

3

drat

something you say when you feel annoyed or upset

(interjection)

*Dad said, "**Drat!**" when he saw...*

[something that made him upset]

ANSWERS WILL VARY

4

one

o	n	e
o	n	e
o	n	e

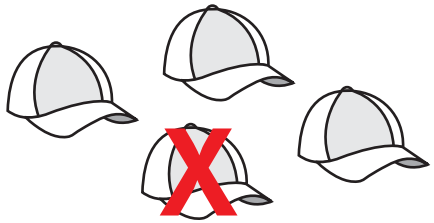

5 *Cross out ☒ one and find the answer.*

1 less than 4 is **3**.

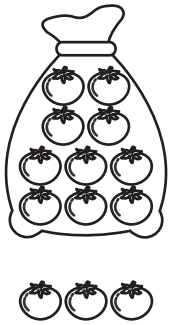

6 *Circle the number word that tells how many.*

seventeen

twelve

thirteen

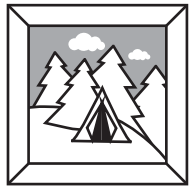

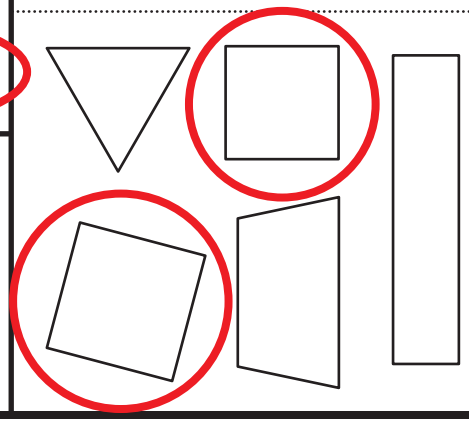

7 *Circle the shapes that are the same shape as the frame.*

8

2 ants are on the grass. 4 ants are on the hill.

How many MORE ants are on the hill than on the grass?

2 more ants

4 – 2 = 2

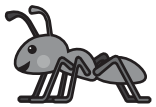

© Second Story Window

ShopSecondStoryWindow.com

Name:

DAY 04

1 *Rewrite the sentence correctly.* i had chips in my bag.

I had chips in my bag.

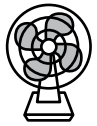

2 *Circle & write the word that has the same vowel sound as the picture.*

had
fun
pit

had

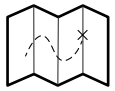

mop
red
tag

tag

3

drat

something you say when you feel annoyed or upset

(interjection)

*What might make you say **drat**?*

[something that makes you upset]

ANSWERS WILL VARY

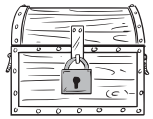

4 **(un-)**

"not" or "to remove"

They decided to **unlock** *the treasure chest.*

un + lock = unlock
prefix

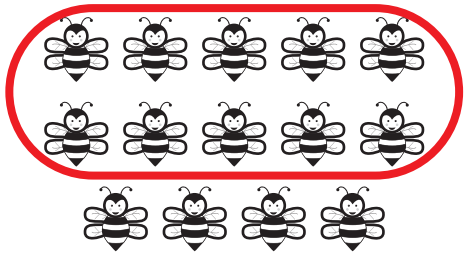

5 *Circle a group of 10. Then write the total amount.*

14

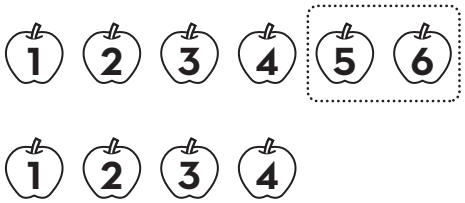

6 *Compare the pictures and write how many more.*

6 is 2 more than 4.

7 *3 bats are flying. Each bat has 2 wings.*
How many wings are there in all?

6 wings

2 + 2 + 2 = 6

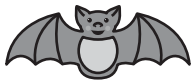

8 *Skip count by 10.*

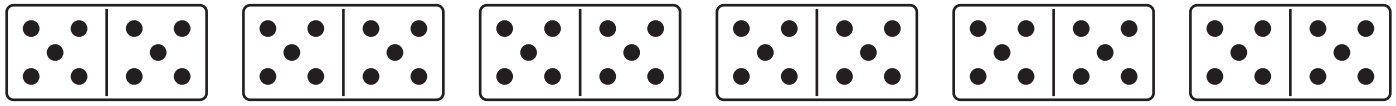

10 **20** **30** 40 **50** **60**

© Second Story Window

Name:

DAY 05

1 *Write a sentence about a sad man. Remember the capital!*

ANSWERS WILL VARY

2 *Write the first word of each sentence with a capital.*

Grab the jam for lunch.
grab

That is such a bad plan!
that

Can you chat with Nan?
can

3 *Draw a line to connect each word to the correct meaning.*

chop	jab	drat
to poke at something	*something to say if you feel annoyed or upset*	*to cut up*

4 **now**

n	o	w
n	o	w
n	o	w

5 *Solve.*

1 + 1 = 2
2 + 3 = 5
5 − 4 = 1
3 − 1 = 2

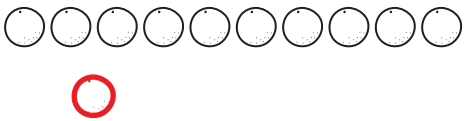

6 *Draw more oranges to make the number.*

11

10 and 1 make **11**.

7 *There are 5 cats. 3 of the cats are black and the rest are tan.* ***How many of the cats are tan?***

2 tan cats
5 - 3 = 2

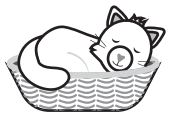

8 *Measure the items.*

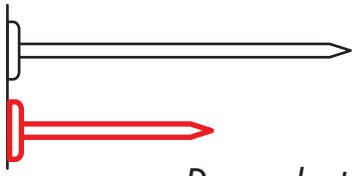

Draw a shorter nail.

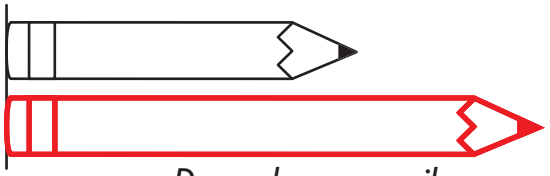

Draw a longer pencil.

© Second Story Window

ShopSecondStoryWindow.com

Name:

DAY 06

1 *What are three things you notice about the sentence below?*

Can a fish clap?

Answers will vary, but may include ideas such as: ***it starts with a capital, ends with a question mark, it has 4 words, 3 words have a short vowel, etc.***

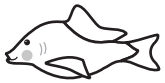

2 *Circle the correct spelling for each picture.*

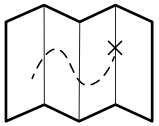

mapp **map** mape

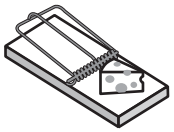

trap trape trab

map **trap**

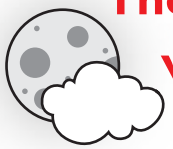

3

dim

not very bright or clear

(adjective)

Clouds made the moon look ***dim***.

What does the moon look like?

The moon is not very bright or clear.

4

the

t	h	e
t	h	e
t	h	e

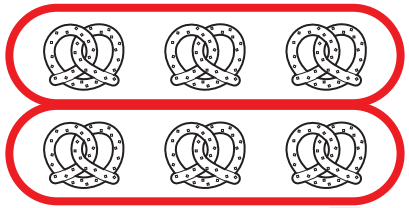

5 *Show how 2 friends can share 6 pretzels so they each get the same number of pretzels.*

Each person will get **3** ***pretzels.***

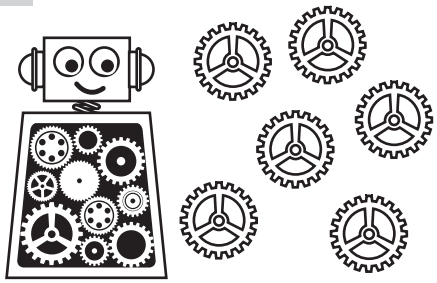

6 *Write the number.*

10 and 6 make **16**.

7 *Use the graph to answer the questions.*

Favorite Kind of Apple

red	yellow	green
𝍸 I	III	𝍸

6 ***kids chose red.***

5 ***kids chose green.***

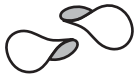

8

Jack ate 3 chips. Then he ate 2 more chips.

How many chips did he eat in all?

5 chips

3 + 2 = 5

© Second Story Window

ShopSecondStoryWindow.com

Name:

DAY 07

1 *Circle the ending punctuation of each sentence.*

Can a fish clap?

One of them did it!

I wish I could snap.

2 *Sort the words by their spelling pattern.*

fish | bath | mash | with

-sh	-th
fish	bath
mash	with

3

dim

not very bright or clear

(adjective)

*What does **dim** have to do with a lamp?*

A lamp might not be very bright.

4 *Write an antonym for each word.*

dry **wet**

little **big**

happy **sad**

***Antonyms** are words that mean the opposite.*

5 *Find the whole and the parts.*

The whole is **7**.

The parts are **5** ***and*** **2**.

6 *How many are there?*

17

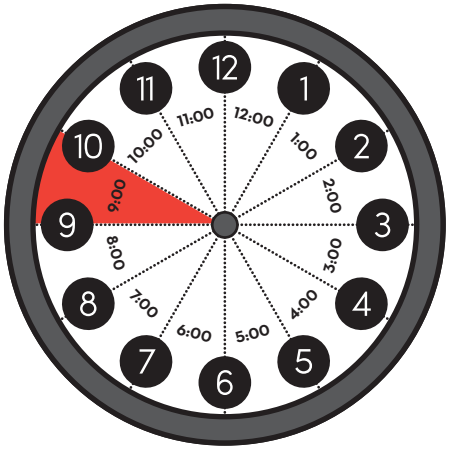

7 *The area between the 9 and 10 is the 9 o'clock hour.* ***Shade the 9 o'clock space.***

8 *Kim had 6 caps. She gave 3 to Will.*

How many caps does she have left?

3 caps

6 – 3 = 3

© Second Story Window

ShopSecondStoryWindow.com

Name:

DAY 08

1 *Write the ending punctuation for each sentence.*

That lamp is too dim___.___

Did he nap in the bath___?___

2 *Write the word that matches each picture.*

chap | nap | clap | rap

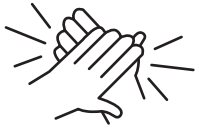

clap

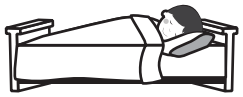

nap

3

dim

not very bright or clear

(adjective)

*The stars were so **dim** that...*

[they were not very bright or clear]

ANSWERS WILL VARY

4

was

w	a	s
w	a	s
w	a	s

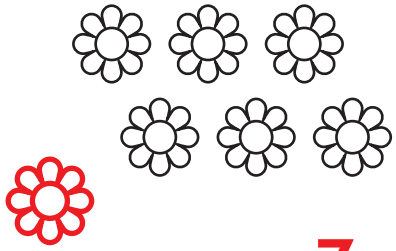

5 *Draw one more flower and find the answer.*

1 more than 6 is ___**7**___.

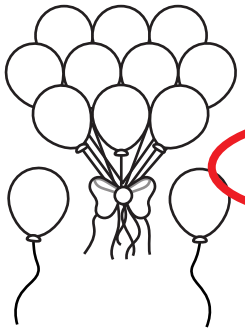

6 *Circle the number word that tells how many.*

nineteen

twelve

eleven

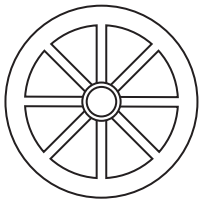

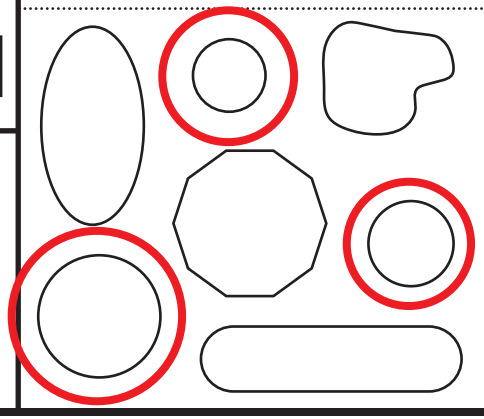

7 *Circle the shapes that are the same shape as the wheel.*

8

There are 6 kids in the sand. There are 2 kids on the grass.

How many MORE kids are in the sand than on the grass?

4 more kids

6 – 2 = 4

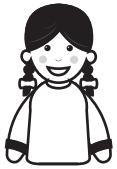

© Second Story Window

ShopSecondStoryWindow.com

Name:

DAY 09

1 *Rewrite the sentence correctly.* that was such a big fish

That was such a big fish!

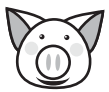

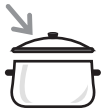

2 *Circle & write the word that has the same vowel sound as the picture.*

pug
sit
bag

sit

hip
log
lad

hip

3

dim

not very bright or clear

(adjective)

*What have you seen that looked **dim**?*

[something that wasn't very bright]

ANSWERS WILL VARY

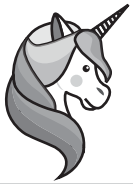

4 **(-ful)**

"full of"

Wanting a unicorn is **wishful** *thinking.*

wish + ___ful___ = wishful
suffix

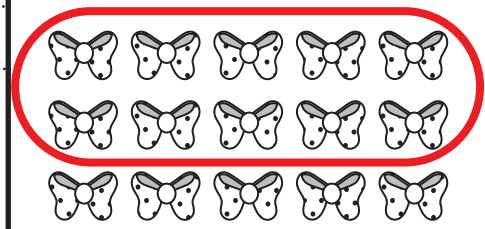

5 *Circle a group of 10. Then write the total amount.*

15

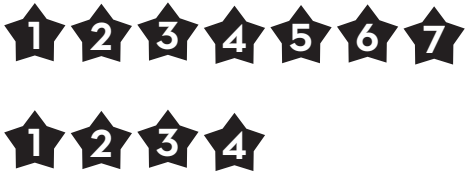

6 *Compare the pictures and write how many more.*

7 is ___3___ more than 4.

7 *There are 2 kids.* ***How many thumbs are there?***

4 thumbs

2 + 2 = 4

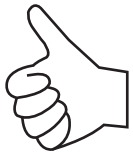

8 *Skip count by 5.*

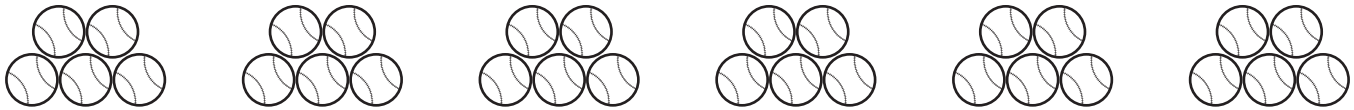

5 10 15 20 25 30

© Second Story Window

ShopSecondStoryWindow.com

Name:

DAY 10

1 *Write a sentence about what you would do if you were rich. Remember the capital and punctuation!*

ANSWERS WILL VARY

2 *Write the first word of each sentence with a capital.*

Was that one for him?
was

That was just an inch.
that

She had such a long nap!
she

3 *Draw a line to connect each word to the correct meaning.*

drat	chum	dim
something to say if you feel annoyed or upset	*not very bright or clear*	*a friend*

4 **until**

u	n	t	i	l
u	n	t	i	l
u	n	t	i	l

5 *Solve.*

6 − 1 = **5**
5 − 2 = **3**
0 + 6 = **6**
3 + 1 = **4**

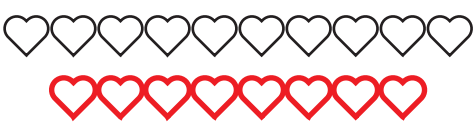

6 *Draw more hearts to make the number.*

18

***10 and 8 make* 18.**

7

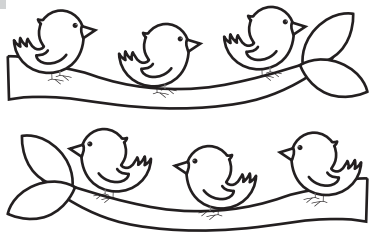

There are* 3 *birds on each branch.

There are 2 branches.

There are* 6 *birds in all.

3 + 3 = **6**

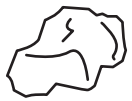

8 *There are 5 scraps of paper. 3 are on the floor and the rest are on the desk.*
How many scraps are on the desk?

2 scraps
5 − 3 = 2

© Second Story Window

ShopSecondStoryWindow.com

SECOND STORY WINDOW

>> Terms of Use <<

The original purchaser of this document is hereby granted permission to reproduce this document specifically for teaching purposes in a single classroom. If you are NOT the original purchaser, please download the item from my store on Teachers Pay Teachers before making any copies. Redistributing, editing, selling, or posting this item or any part thereof on the Internet is strictly prohibited without first gaining permission from the author. Violations are subject to the penalties of the Digital Millennium Copyright Act.

Please contact us if you wish to be granted special permission or if you have a question about the usage of this product.

>> Which Means? <<

You **CANNOT** copy this resource for others... but you **CAN** tell them all about it!

You **CANNOT** put a copy this resource online... but you **CAN** link to the item in our store!

You **CANNOT** change or sell this resource...because, well, c'mon! It took a long time and a lot of effort for us to make it!

THANK YOU
FOR YOUR DOWNLOAD!

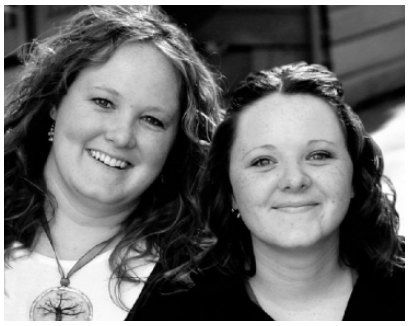

SHOP

Hello there! We are a set of sisters who are the brains behind the 'Second Story Window' brand. We are both former 2nd grade teachers and current preschool teachers with a combined 17 years experience in the classroom. We love to make life just a little easier for teachers by designing curriculum that is both rigorous and easy-to-use!

Emily & Heidi

TRANSFORM YOUR
Word Work INTO
Word Play
- A COMPREHENSIVE PHONICS CURRICULUM -

Ready to take your word work to the next level?

CLICK THE BUTTON BELOW TO TRY OUT OUR PHONICS CURRICULUM... COMPLETELY FREE!

I WANT WORD PLAY!

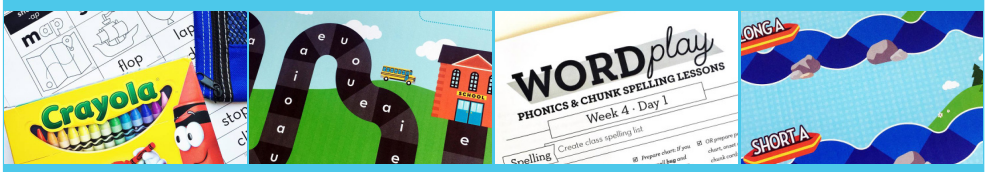